Telling the Time

Write down the time each clock is showing on the line underneath.

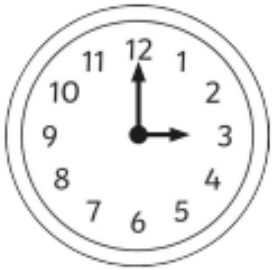

_____

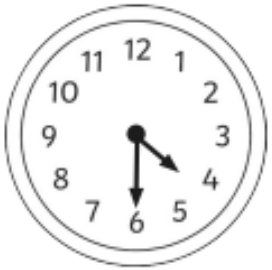

_____

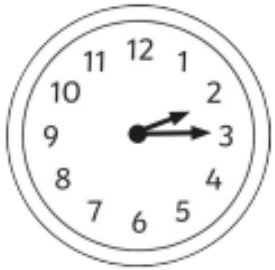

_____

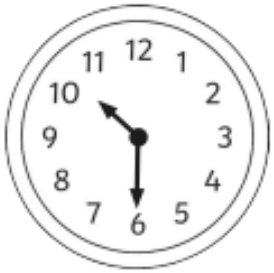

_____

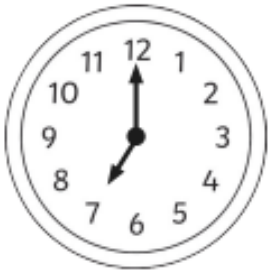

_____

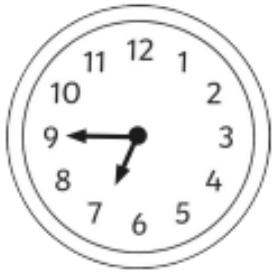

_____

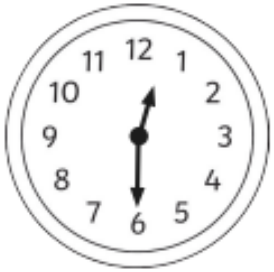

_____

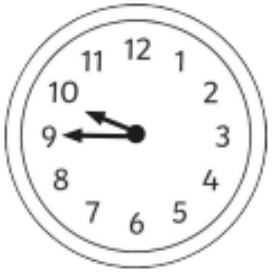

_____

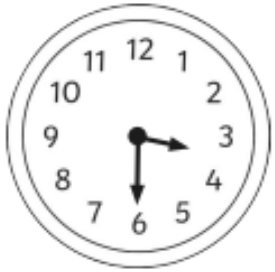

_____

Drawing the hands on the clock.

Using two different colours, can you show the time on the clock?

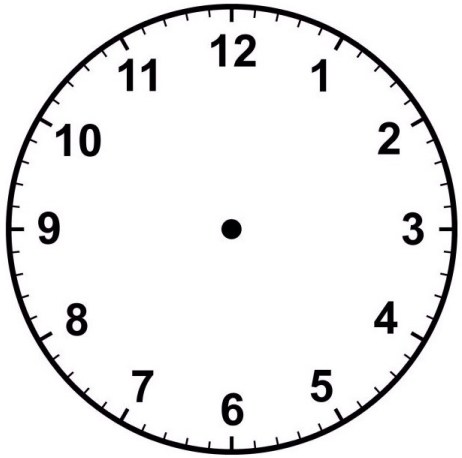

20 minutes to 3.

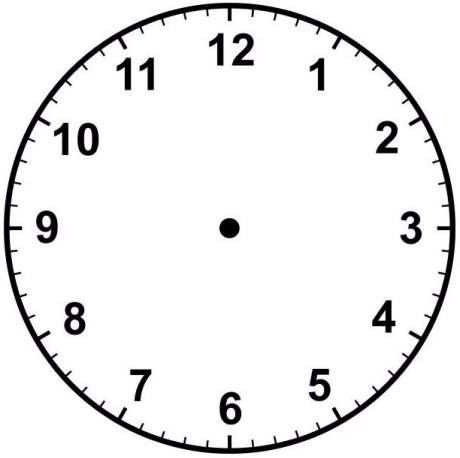

5 minutes past 4.