Year 2
Division

Name _____

1

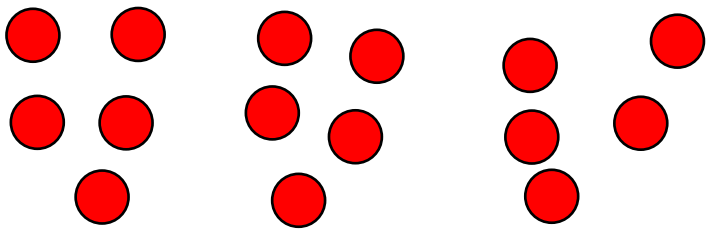

Circle groups of 5 counters.

1 mark

2

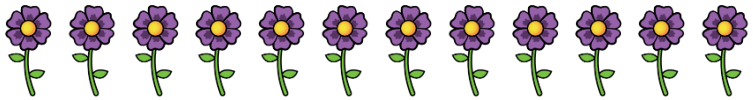

Mo is putting 12 flowers into pots.

He puts 2 flowers into each pot.
How many pots does he need?

_____ pots

1 mark

3 Dora has 10 sweets.

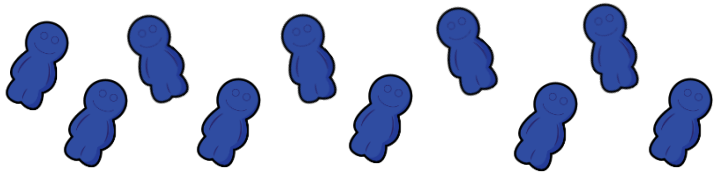

She shares them equally between 2 plates.

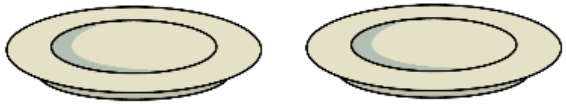

How many sweets are on each plate?

_____ sweets

1 mark

4

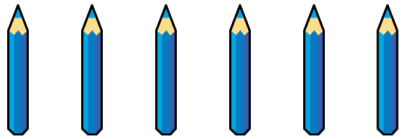

Three children share 6 crayons equally.

They want to know how many they will get each.

Complete the number sentence to help them.

☐ ÷ ☐ = ☐

1 mark

5

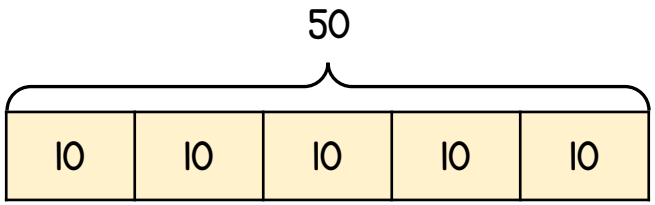

Here is a bar model.

Use it to complete the number sentences.

50 ÷ ☐ = 10 50 ÷ 10 = ☐

2 marks

6 You may use the number lines to help you.

Work out 90 ÷ 10 =

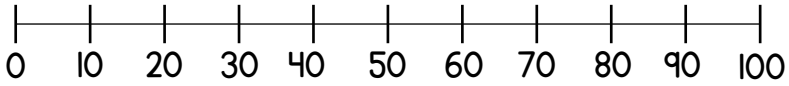

Work out 14 ÷ 2 =

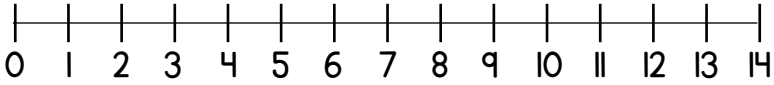

2 marks

7 Use < , > or = to complete the number sentence.

35 ÷ 5 ◯ 40 ÷ 10

1 mark

8

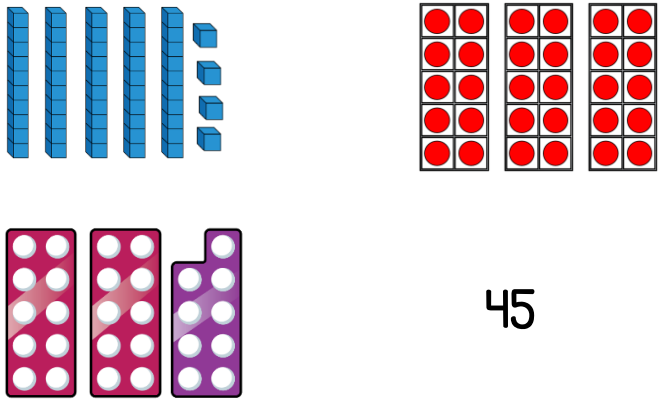

Circle the odd numbers.

2 marks

9 Teddy has 20 pence in 2p coins.
He uses 7 of the coins to buy a drink.
How many 2p coins does he have left?

_____ coins

1 mark

Circle how confident you feel with division.

1	2	3	4	5
Not confident				Very confident